Name: _____ Date: _____

Newton Rocket Car Activity —
Newton Rocket Car Data Worksheet – Page 2

Instructions

Write down how far the Newton Rocket Car traveled for each test.

3 Rubber Band and **0 extra weights:**

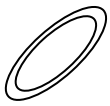 + 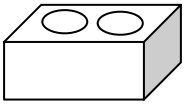 = _____ (distance traveled – in cm)

3 Rubber Band and **1 extra weight:**

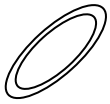 + 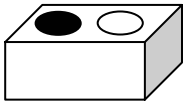 = _____ (distance traveled – in cm)

3 Rubber Band and **2 extra weights:**

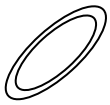 + 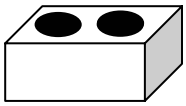 = _____ (distance traveled – in cm)

If you have extra time, make up your OWN combination…

__ Rubber Bands and **__ extra weights:**

+ 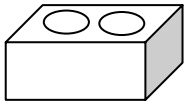 = _____ (distance traveled – in cm)

__ Rubber Bands and **__ extra weights:**

+ 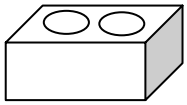 = _____ (distance traveled – in cm)

__ Rubber Bands and **__ extra weights:**

+ 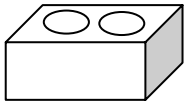 = _____ (distance traveled – in cm)