Name: _____ Date: _____

Newton Rocket Car Activity —
Newton Rocket Car Data Worksheet

Instructions

Write down how far the Newton Rocket Car traveled for each test.

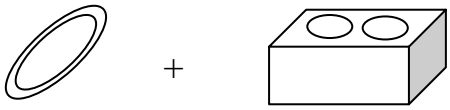

1 Rubber Band and **0 extra weights:**

= _____ (distance traveled – in cm)

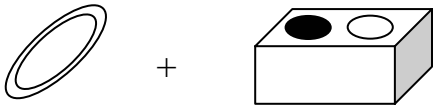

1 Rubber Band and **1 extra weight:**

= _____ (distance traveled – in cm)

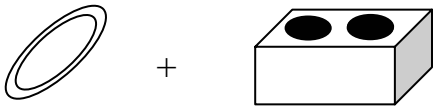

1 Rubber Band and **2 extra weights:**

= _____ (distance traveled – in cm)

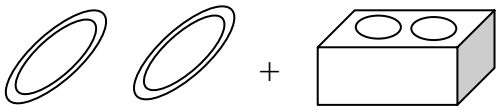

2 Rubber Bands and **0 extra weights:**

= _____ (distance traveled – in cm)

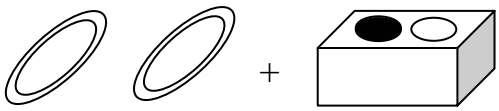

2 Rubber Bands and **1 extra weight:**

= _____ (distance traveled – in cm)

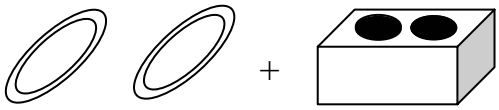

2 Rubber Bands and **2 extra weights:**

= _____ (distance traveled – in cm)